Naming Fractions

Name:

Determine which letter best describes the shaded portion.

1)

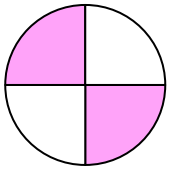

A. two-halves
B. three-quarters
C.

2)

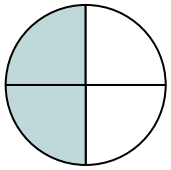

A. one-fourth
B.
C. two-halves

3)

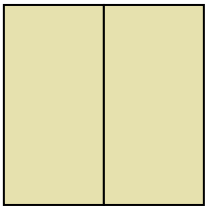

A. one-quarter
B.
C. three-fourths

4)

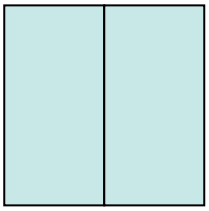

A. two-quarters
B. three-fourths
C. four-fourths

5)

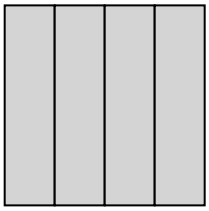

A. four-fourths
B. three-thirds
C.

6)

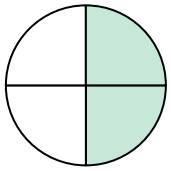

A. three-fourths
B.
C. three-thirds

7)

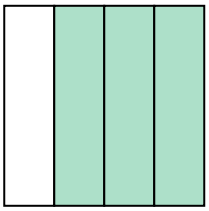

A. two-thirds
B.
C. four-quarters

8)

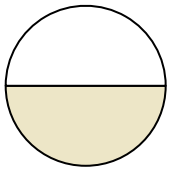

A.
B. two-quarters
C.

9)

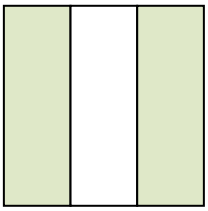

A. two-thirds
B. three-fourths
C. four-quarters

10)

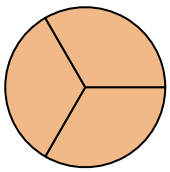

A.
B. two-thirds
C.

11)

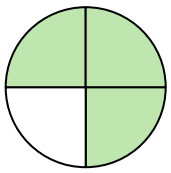

A. three-quarters
B. two-halves
C.

12)

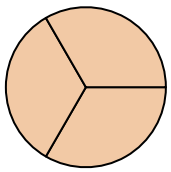

A. four-fourths
B.
C.

Answers

1. _____
2. _____
3. _____
4. _____
5. _____
6. _____
7. _____
8. _____
9. _____
10. _____
11. _____
12. _____

1-10	92	83	75	67	58	50	42	33	25	17
11-12	8	0								

Naming Fractions

Name: **Answer Key**

Determine which letter best describes the shaded portion.

1)

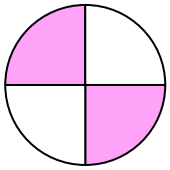

A. two-halves
B. three-quarters
C.

2)

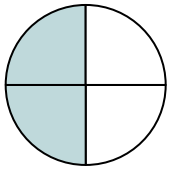

A. one-fourth
B.
C. two-halves

3)

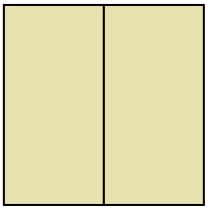

A. one-quarter
B.
C. three-fourths

4)

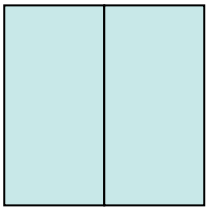

A. two-quarters
B. three-fourths
C. four-fourths

5)

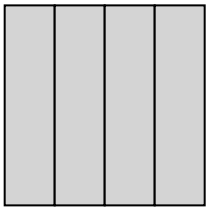

A. four-fourths
B. three-thirds
C.

6)

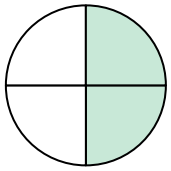

A. three-fourths
B.
C. three-thirds

7)

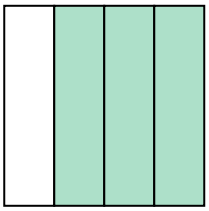

A. two-thirds
B.
C. four-quarters

8)

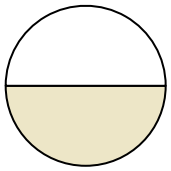

A.
B. two-quarters
C.

9)

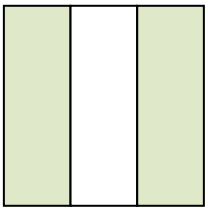

A. two-thirds
B. three-fourths
C. four-quarters

10)

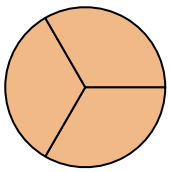

A.
B. two-thirds
C.

11)

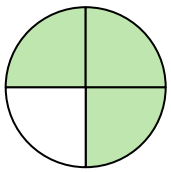

A. three-quarters
B. two-halves
C.

12)

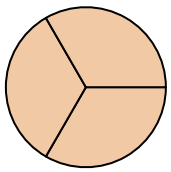

A. four-fourths
B.
C.

Answers

1. A
2. C
3. A
4. A
5. B
6. C
7. A
8. B
9. B
10. B
11. A
12. A

1-10	92	83	75	67	58	50	42	33	25	17
11-12	8	0								